どんなきまりごとのならび？

「系列完成」

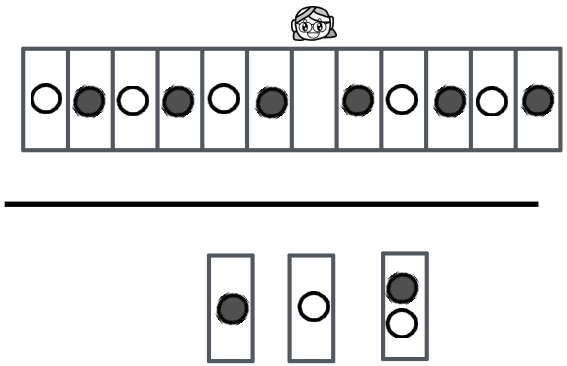

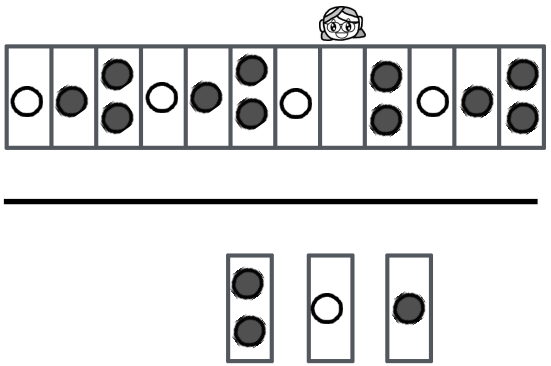

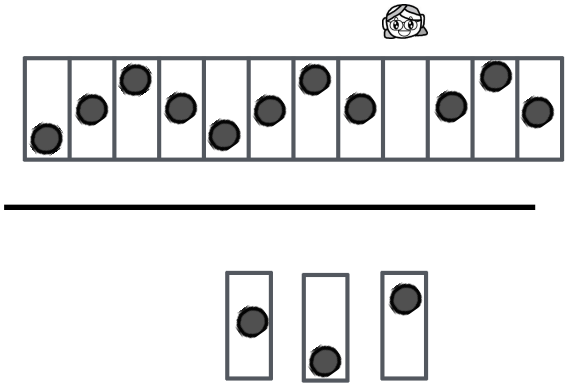

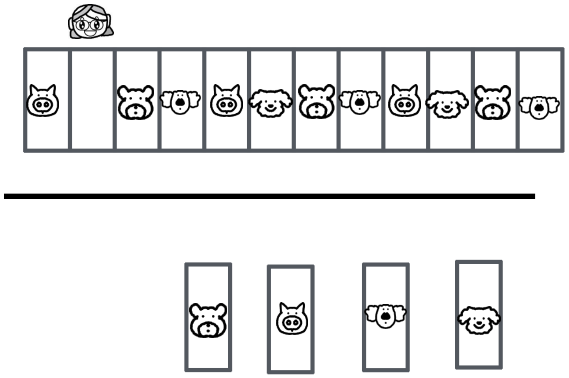

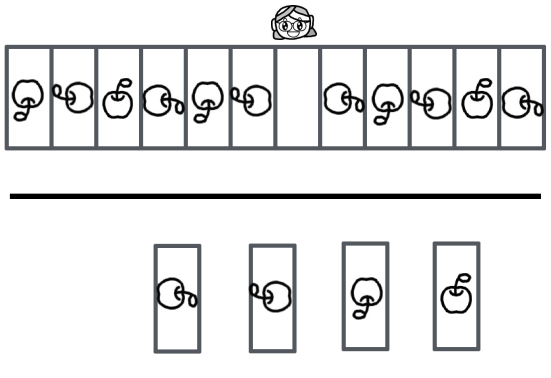

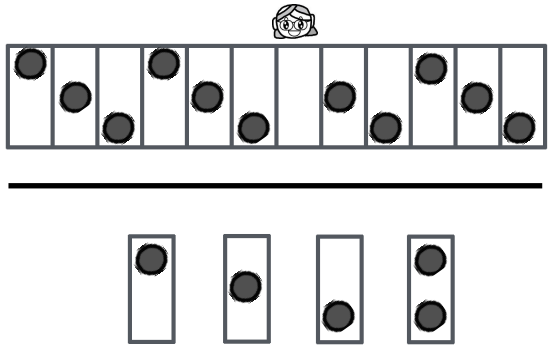

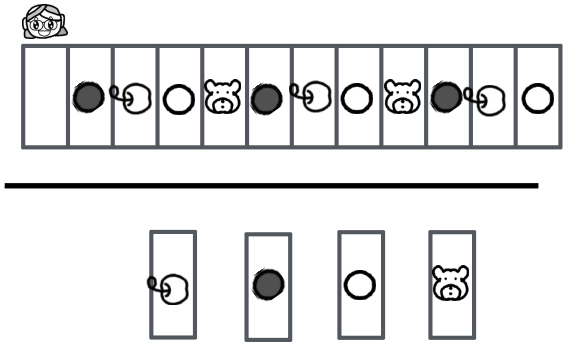

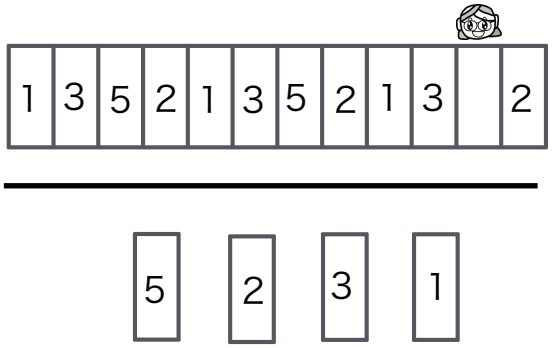

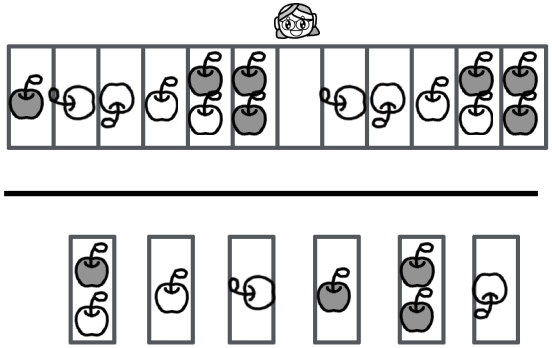

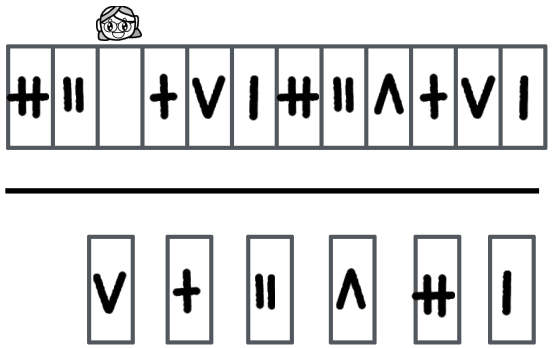

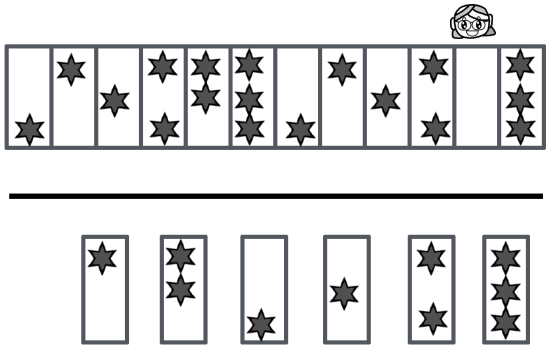

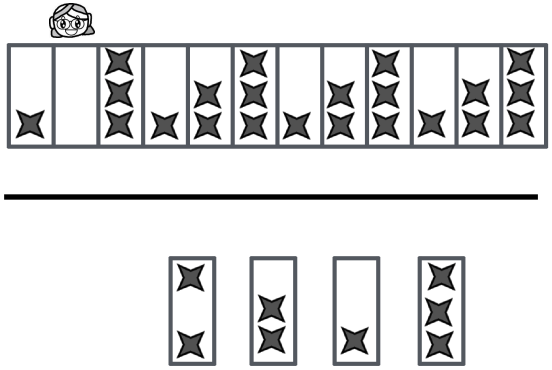

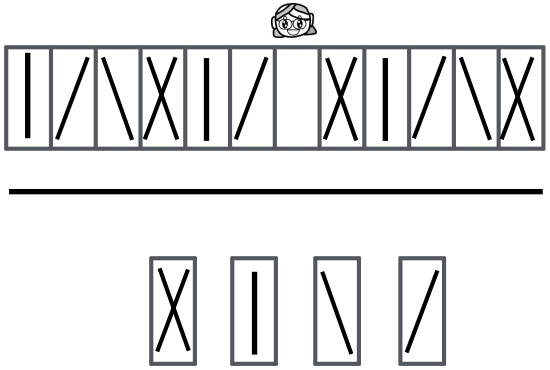

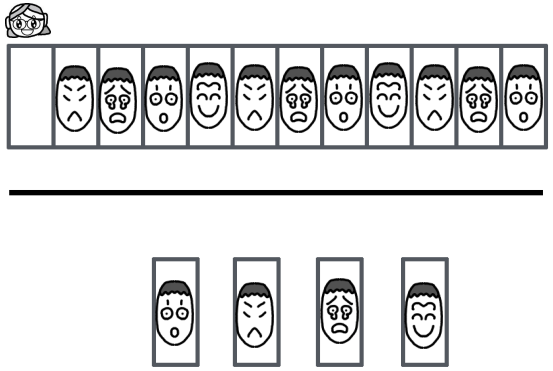

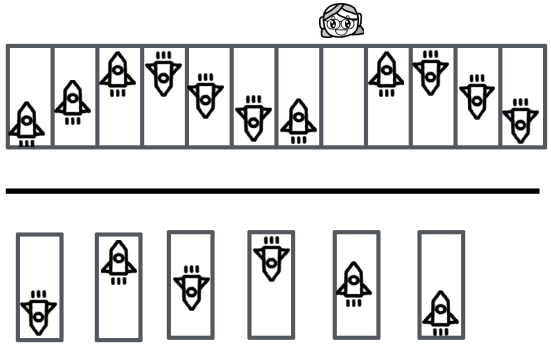

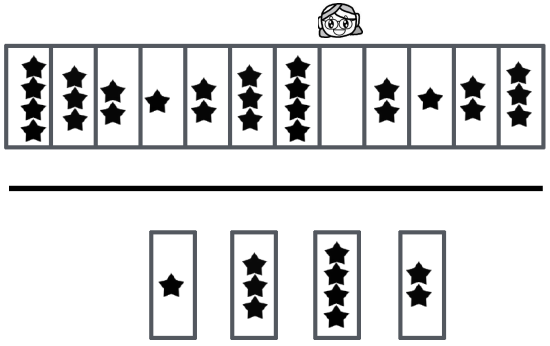

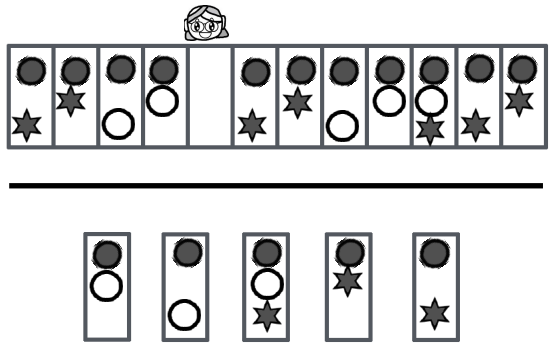

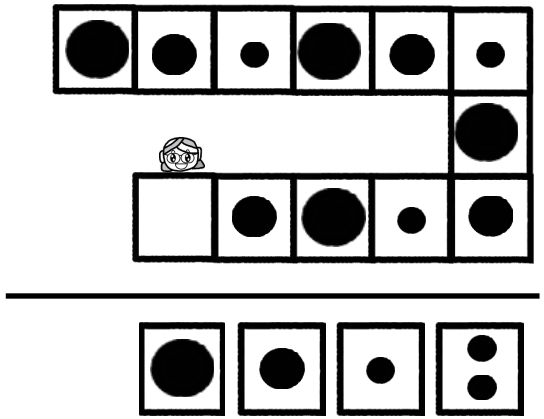

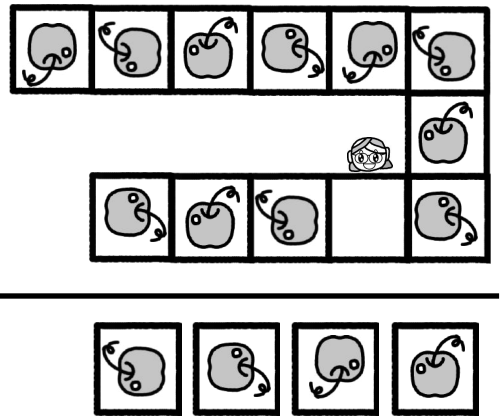

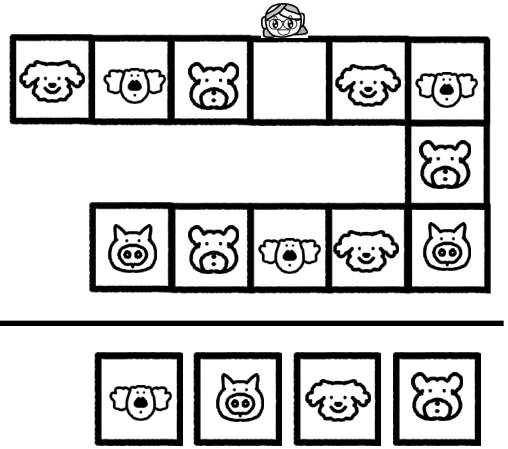

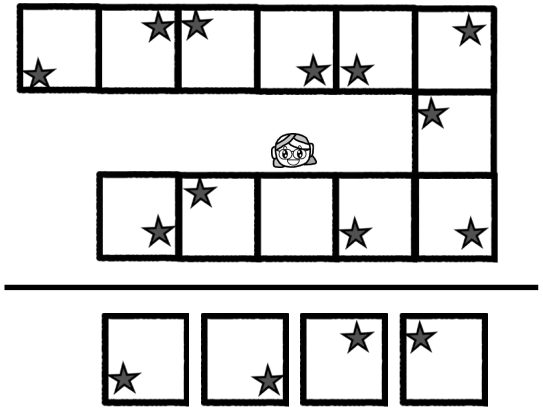

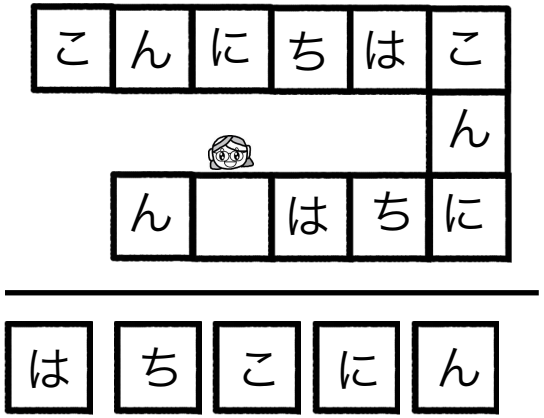

ある決まり事で並んでいます。
空いている所の絵（形）を見つけましょう。

レインボー先生

こんにちはこ
ん
んはちに
はちこにん

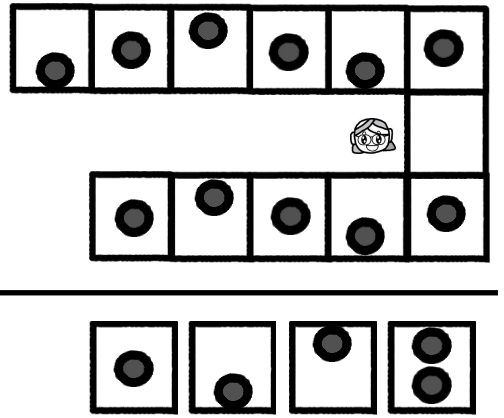

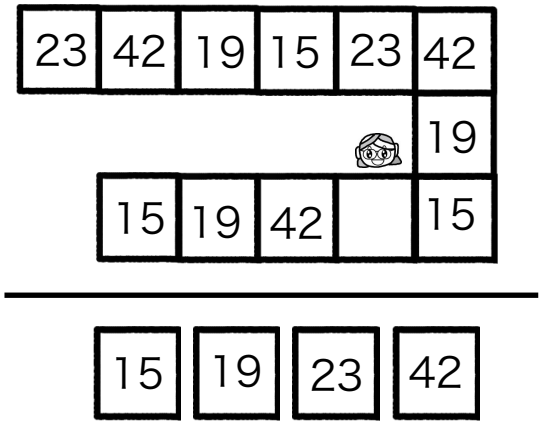
23 42 19 15 23 42
19
15 19 42 15
15 19 23 42

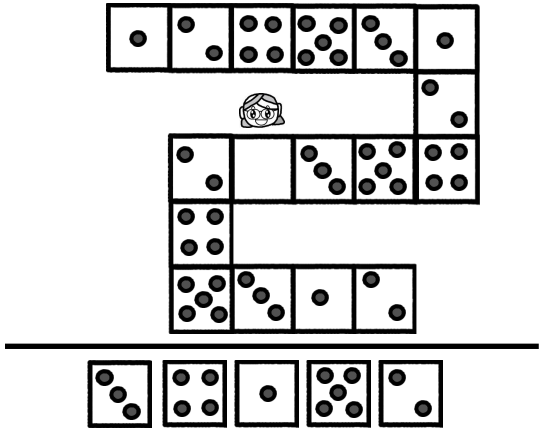

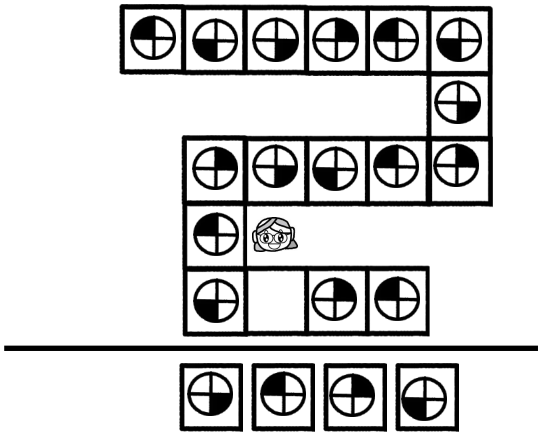

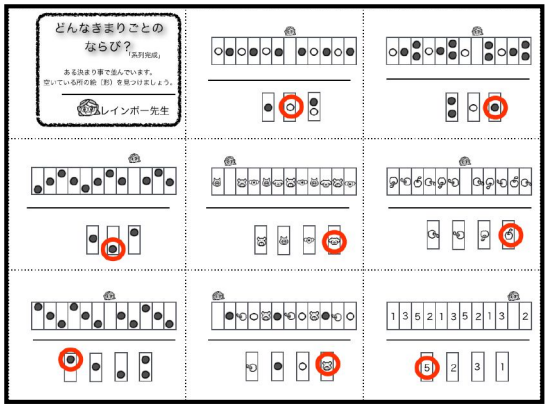

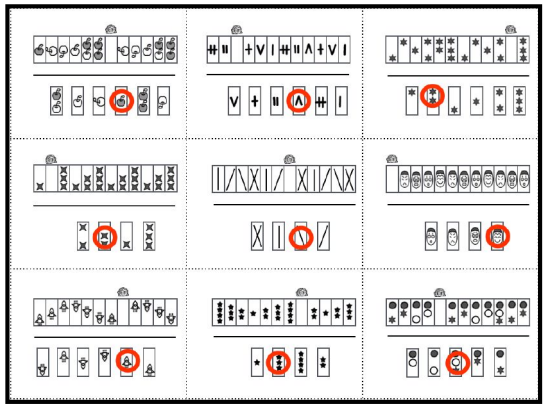

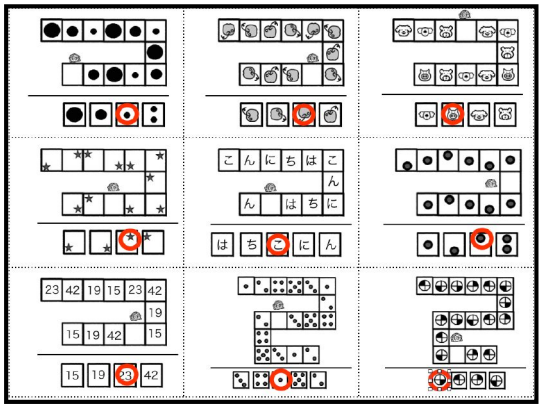

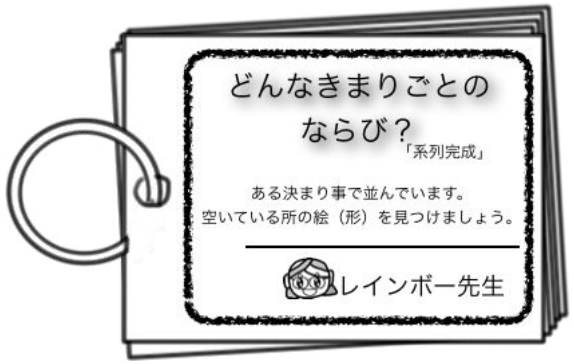

厚紙に貼り点線の所を
切りとりカードにして
お使い下さい