

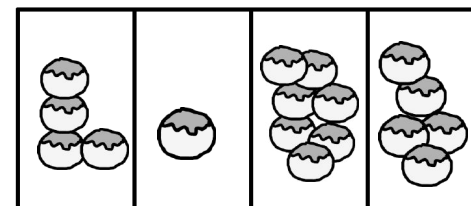

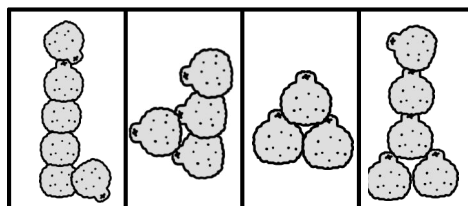

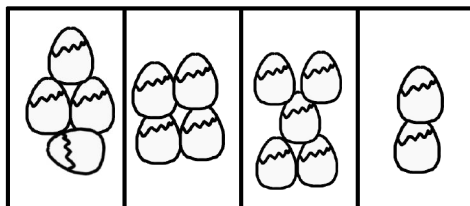



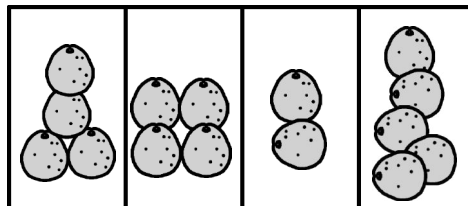

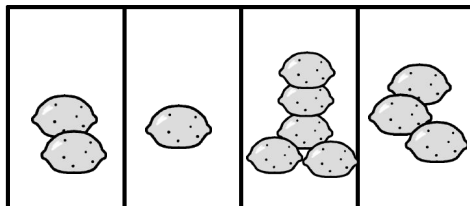

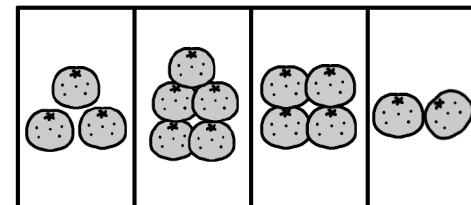

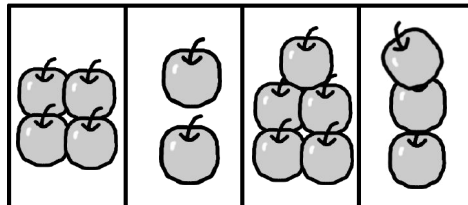

どれとどれを
あわせたかず？





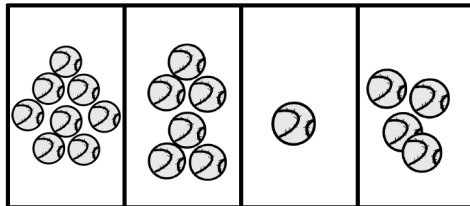





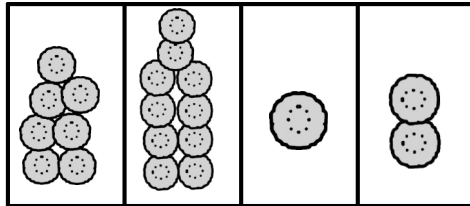
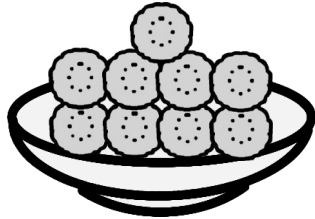
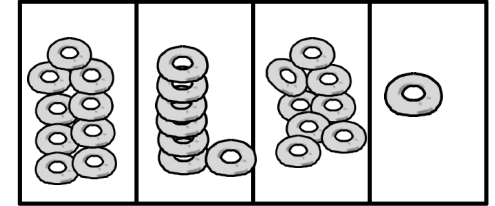

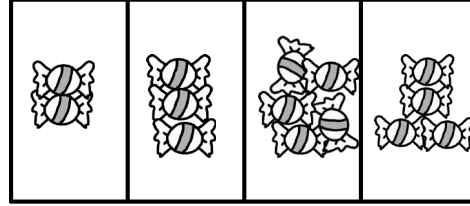



「数の分割」


上の絵の数は下のどの数とどの数を
合わせたものでしょうか



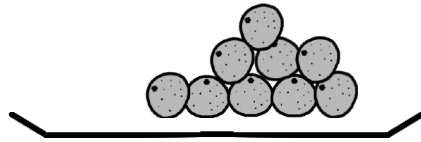
レインボー先生








	1 apple	2 apples
3 apples	2 apples	2 apples



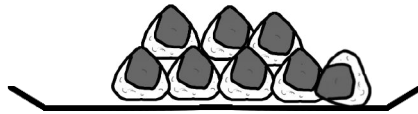
	5 oranges	3 oranges
4 oranges	2 oranges	3 oranges



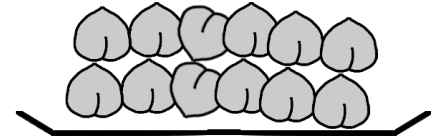
	3 pumpkins	4 pumpkins
5 pumpkins	1 pumpkin	1 pumpkin



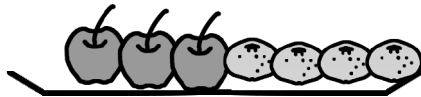
	2 carrots	5 carrots
5 carrots	1 carrot	2 carrots



	3 watermelons	5 watermelons
3 watermelons	2 watermelons	3 watermelons




	2 peaches	5 peaches
6 peaches	4 peaches	2 peaches



	3 apples	2 oranges
2 apples	3 apples	3 oranges



	3 strawberries	2 bananas
2 strawberries	1 strawberry	2 bananas



	1 apple	4 oranges
2 apples	3 apples	2 oranges

どれとどれを
あわせたかず？
数の分割
上の絵の数は下のどの数とどの数を
合わせたものでしょうか

レインボー先生

どれとどれを
あわせたかず？
「数の分割」
上の絵の数は下のどの数とどの数を
合わせたものでしょうか

レインボー先生

厚紙に貼り点線の所を
切りとりカードにして
お使い下さい