レインボー先生

四天王寺学園小学校
2012過去問

みんなで過去問に挑戦
絞った学習方法は的が小さくなり
当たりません。
いろんな学校の問題に挑戦すると
学力がアップ！

この過去問は学力アップの為、問題数や内容を少しかえている類似問題です。

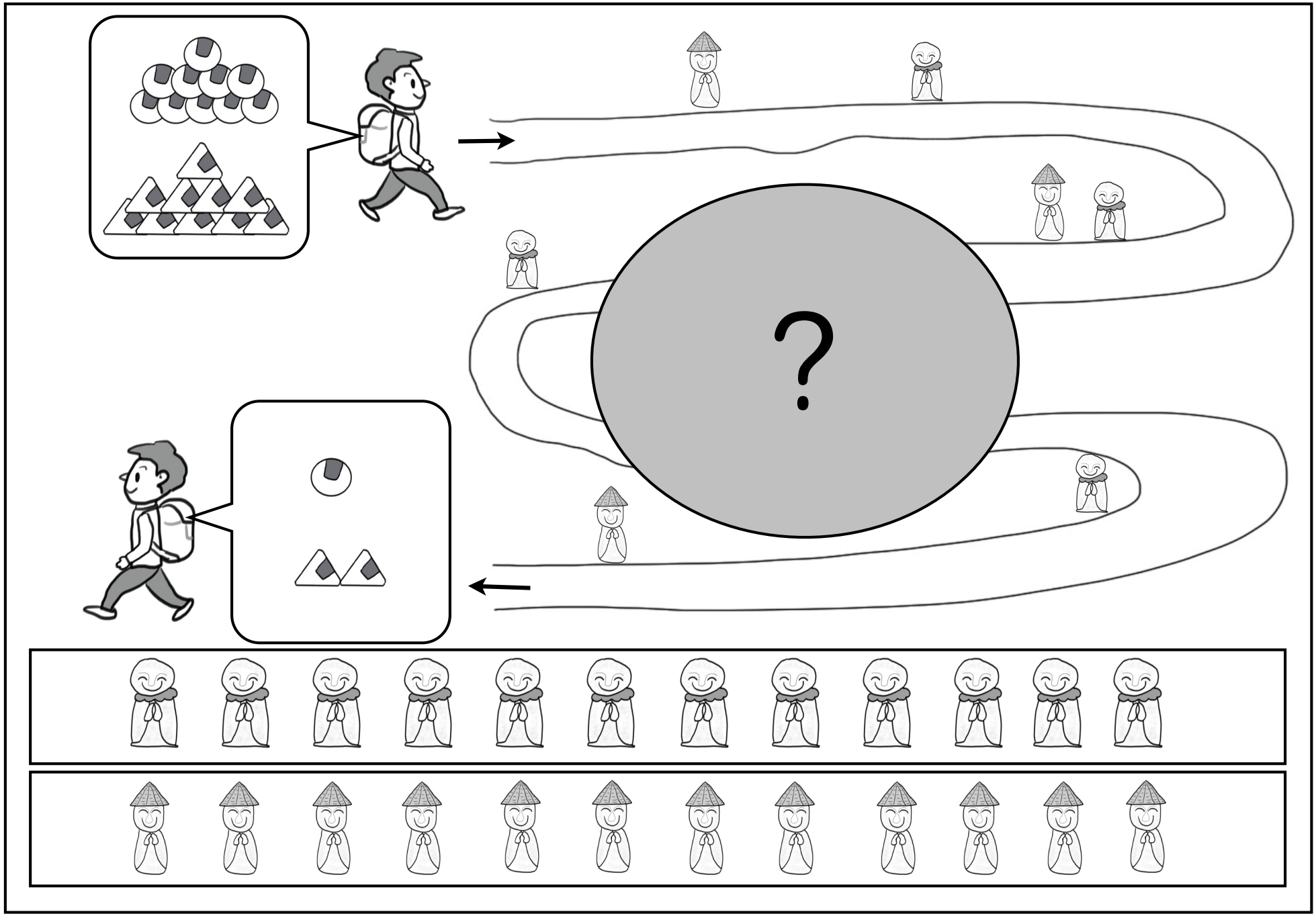

男の人が丸いおにぎりと△のおにぎりを10個ずつリュックに入れて歩きます。よだれかけをしている地蔵さんには○おにぎりを1個ずつ、笠（かさ）をかぶっている地蔵さんには△おにぎりを2個ずつお供えしました。リュックには丸いおにぎり1個、△のおにぎり2個が残りました。では？の丸いところには地蔵さんはどれだけ隠れているでしょうか。
その数だけ赤色の○を下の地蔵さんに付けましょう。

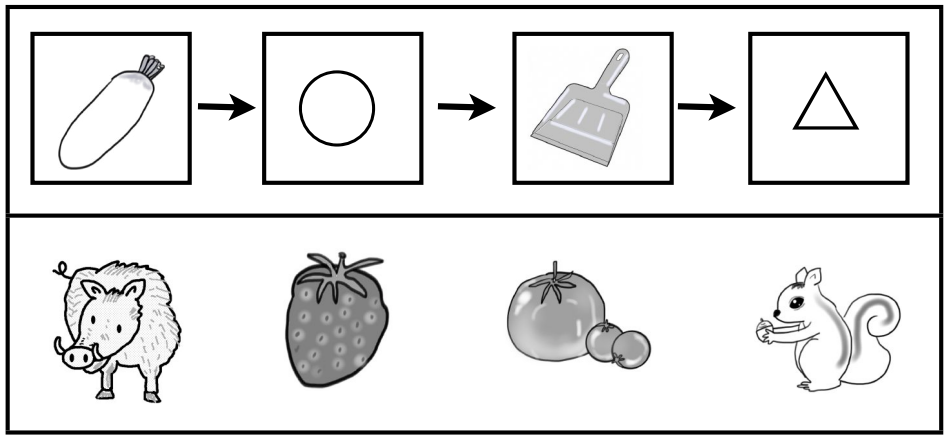

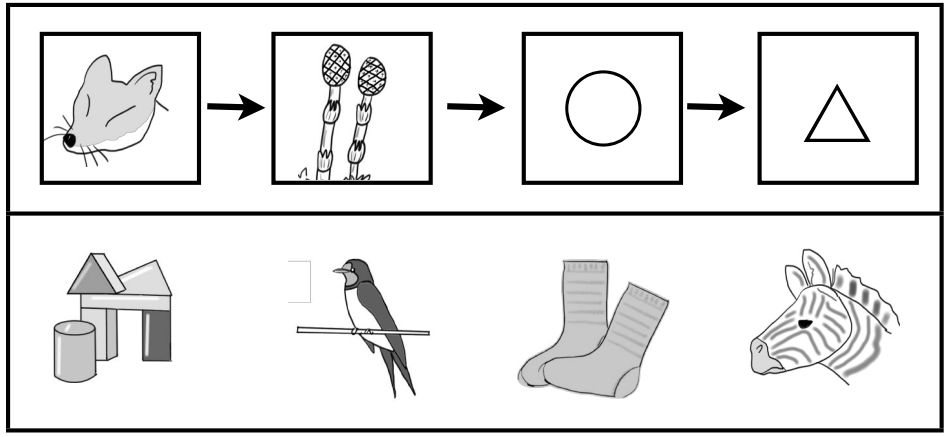

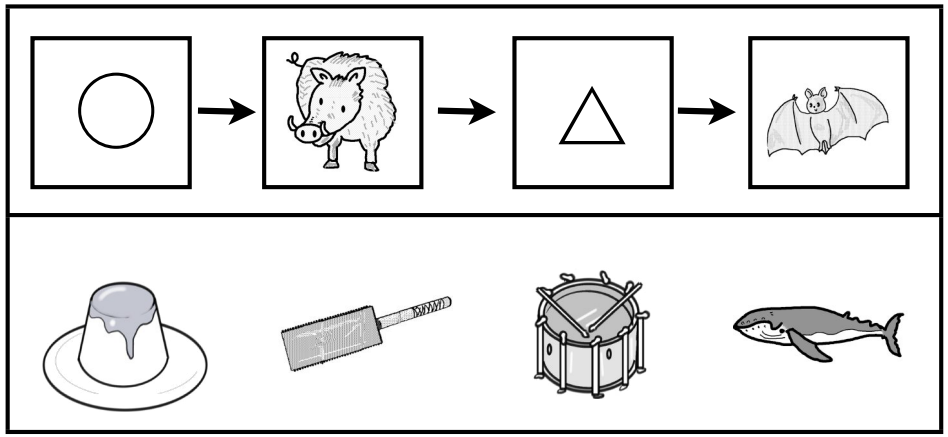

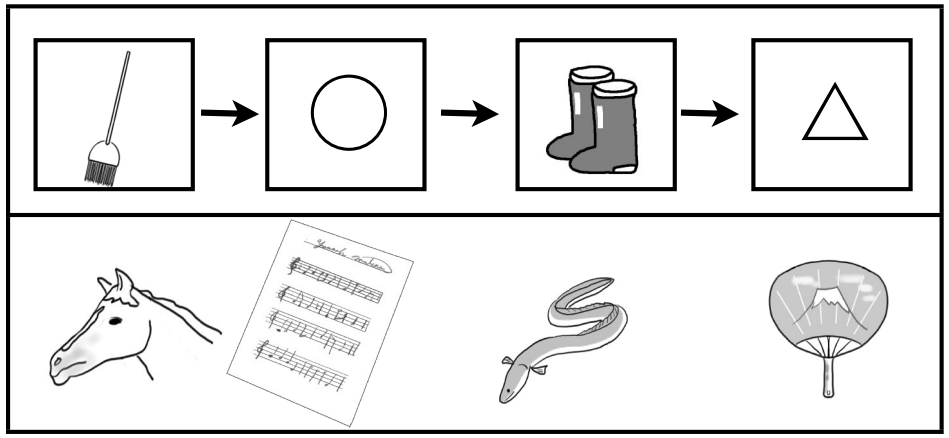

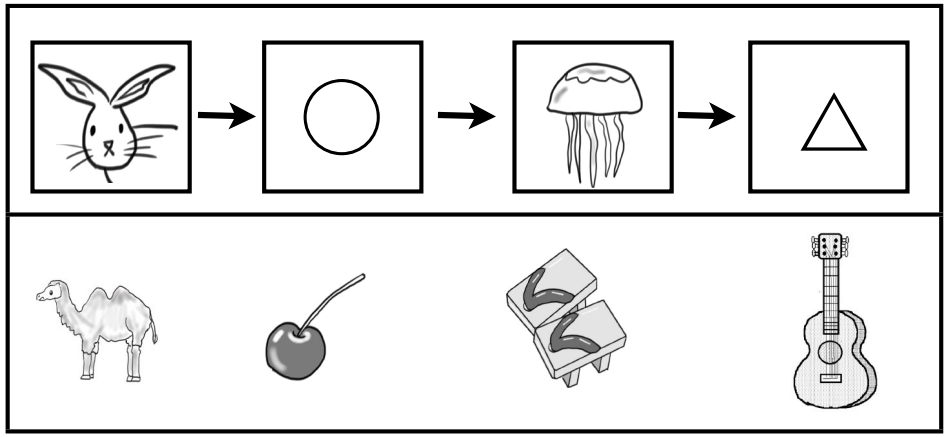

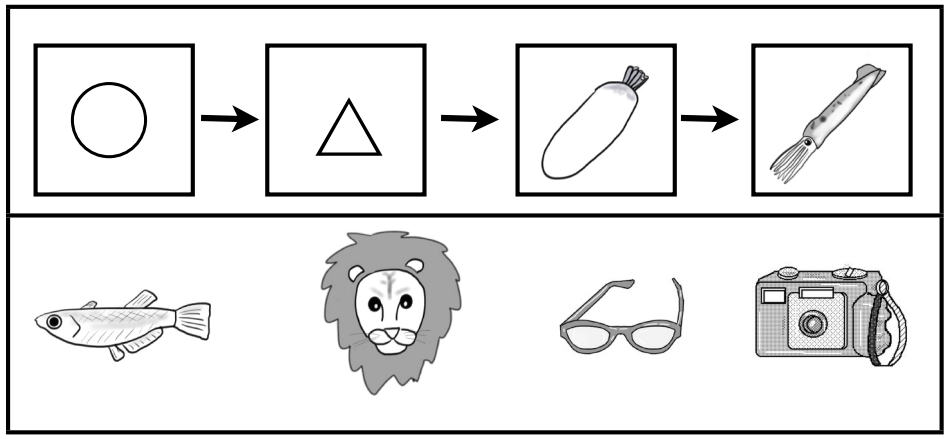

左の絵の2番目の言葉で始まるものが右の箱にくるとすると、○や△の所には下のどの絵が入るとよいでしょうか。見つけてその印を青色で付けましょう。

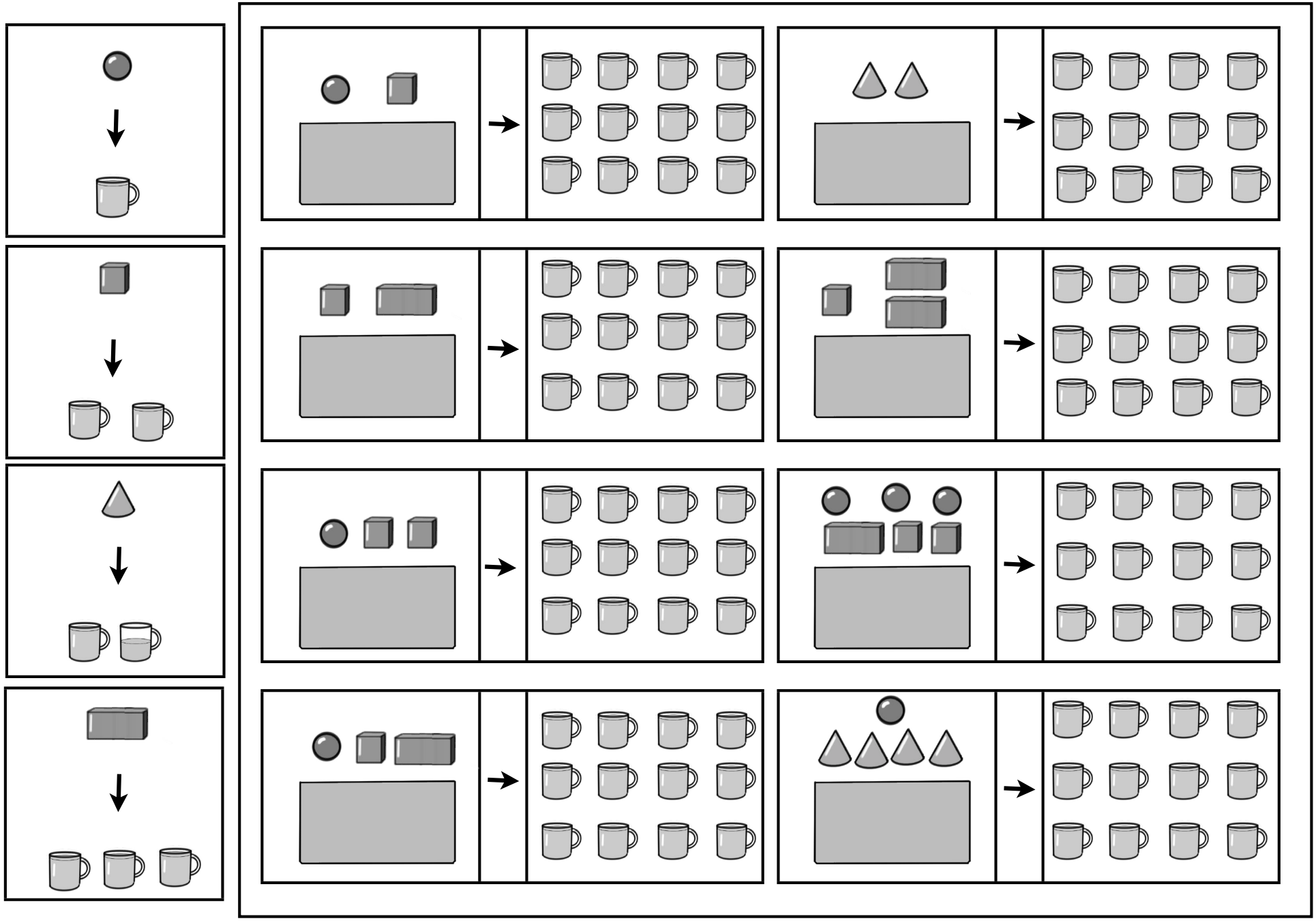

いろいろな形の鉄を水そうに入れると左端のお約束のように水が溢れます。水そうの上の鉄を全部入れると何杯分の水が溢れますか。その数だけ緑色で〇を付けなさい。

四天王寺学園小学校2012　聞き取り（知識）

レインボー先生

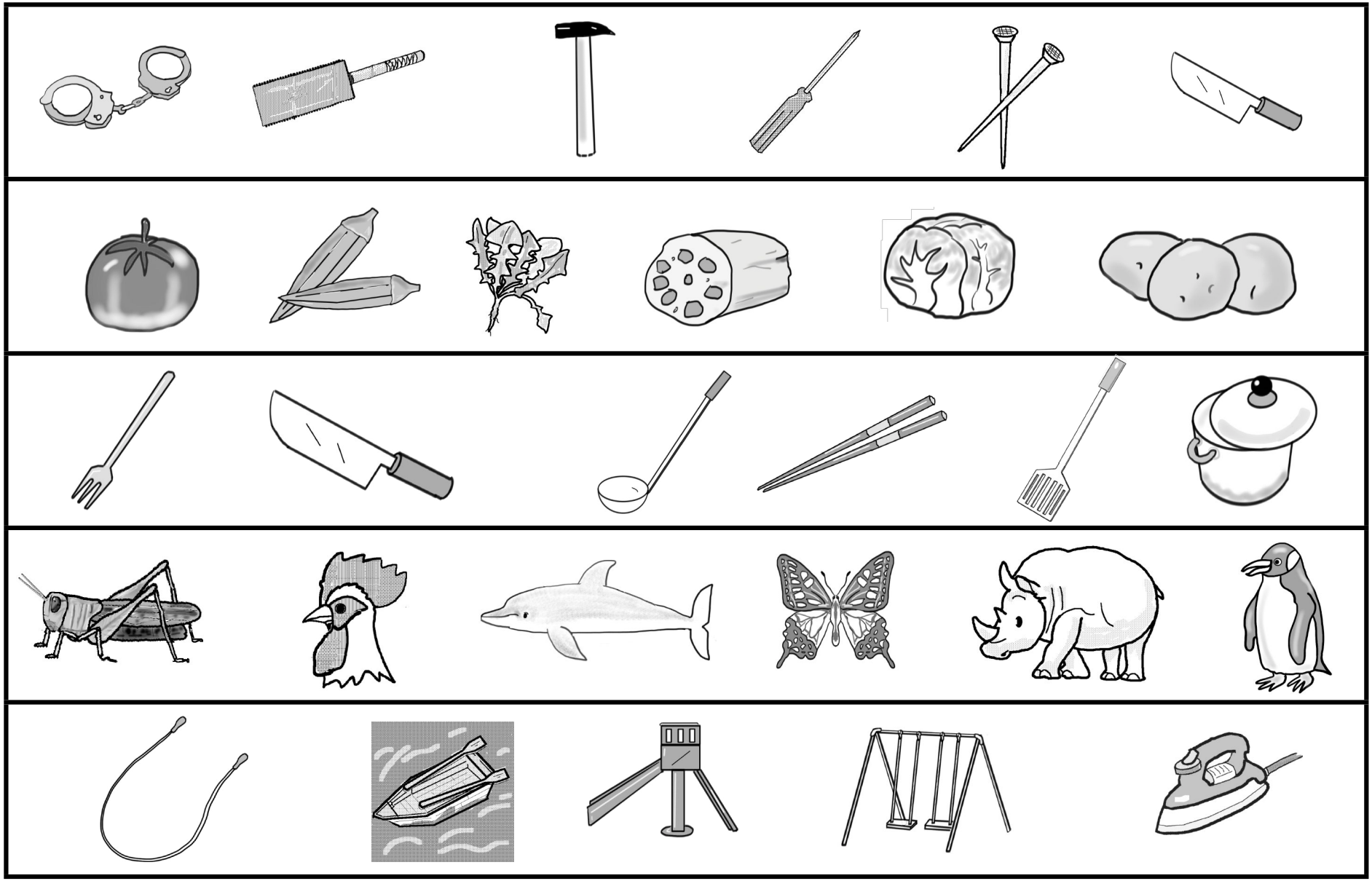

1段目　大工さんが使わない道具に青色で〇を付けなさい。
2段目　土の中で育つ食べ物に青色で〇を付けなさい。
3段目　食事をする時に使う道具に青色で〇を付けなさい。
4段目　お母さんのお腹の中から同じ姿で産まれてくるものに青色の〇を付けなさい。
4段前　「こぐもの」に青色で〇を付けなさい。

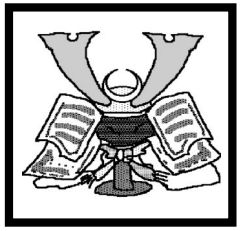
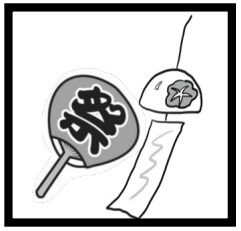

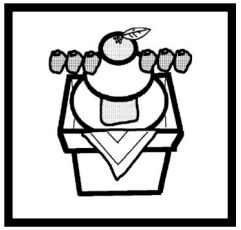
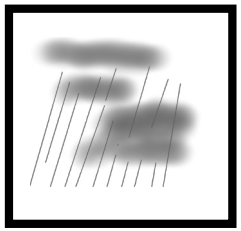
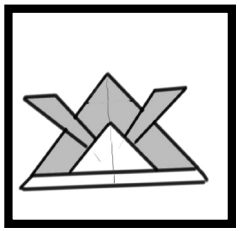
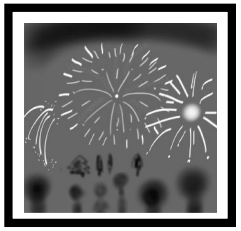
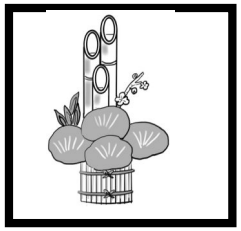
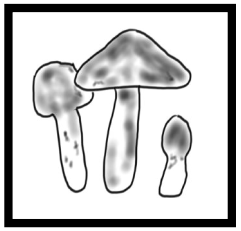
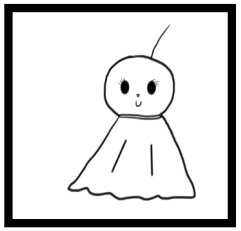
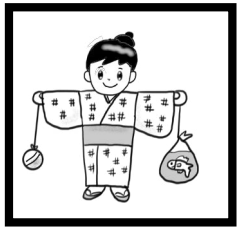
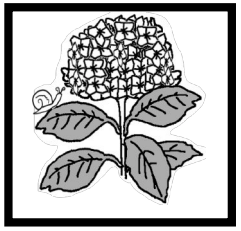
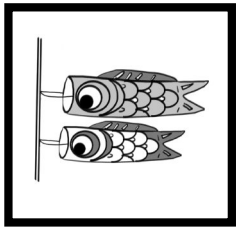
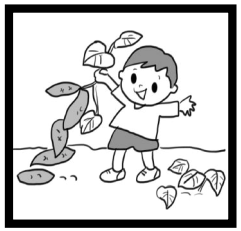
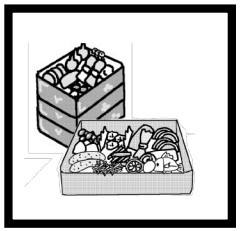
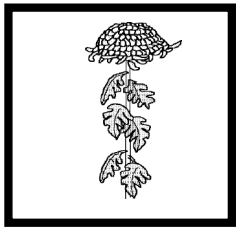

同じ仲間の絵どうし鉛筆で結びましょう。

四天王寺学園小学校2012　鏡

レインボー先生

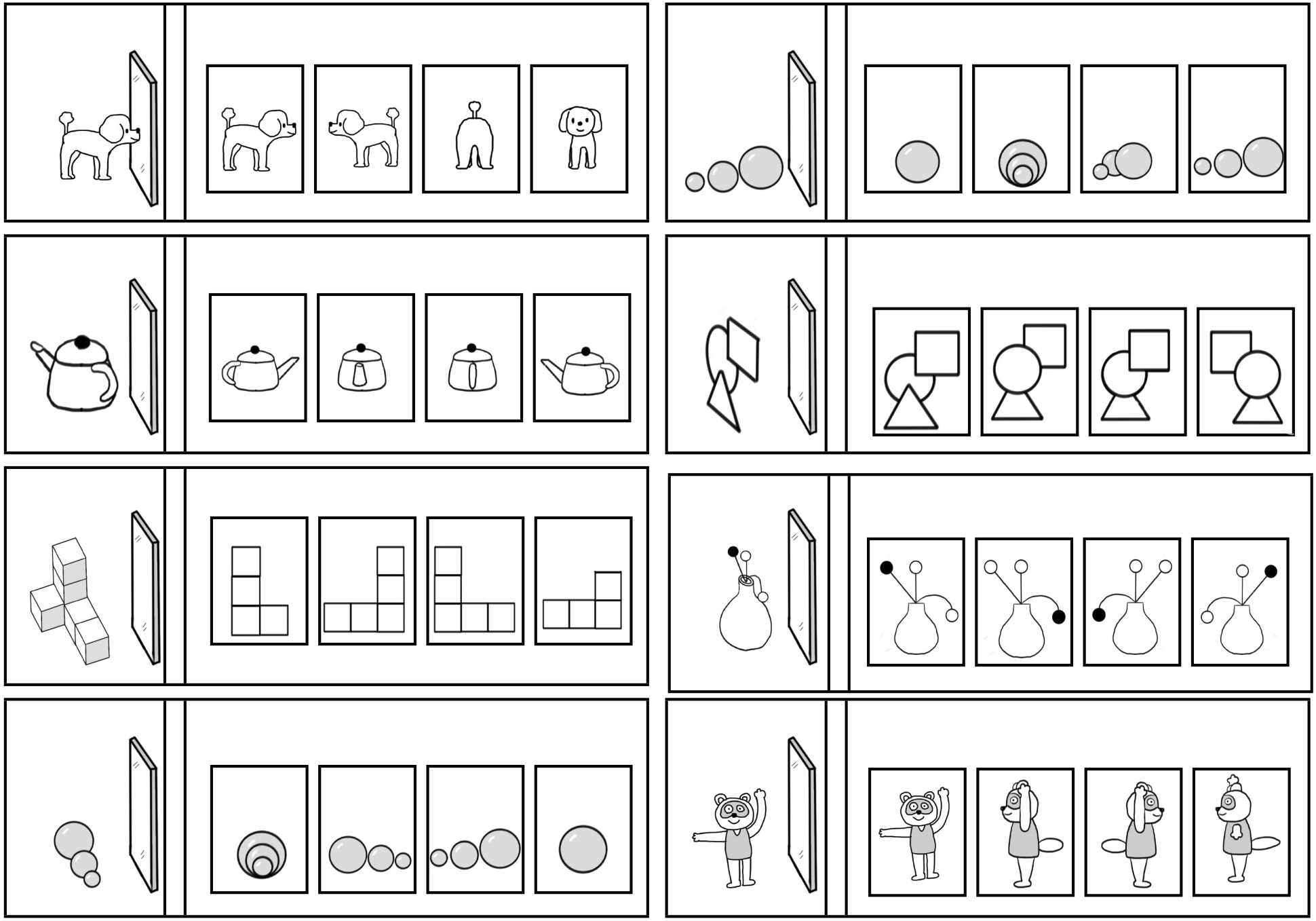

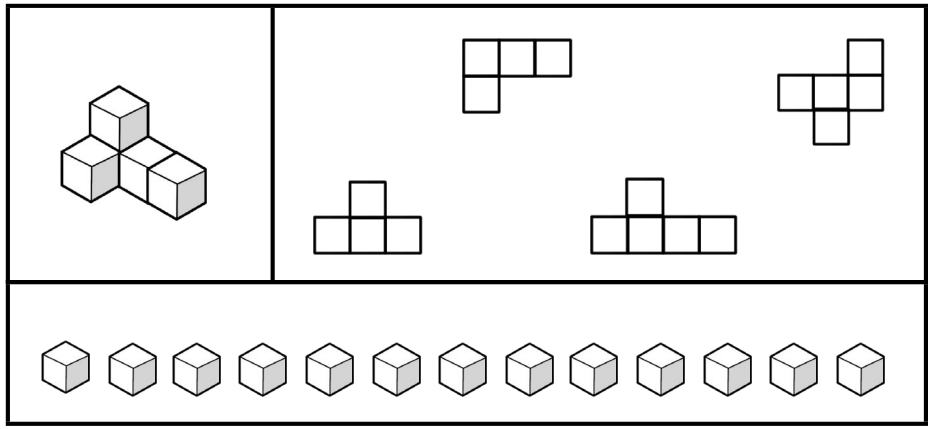

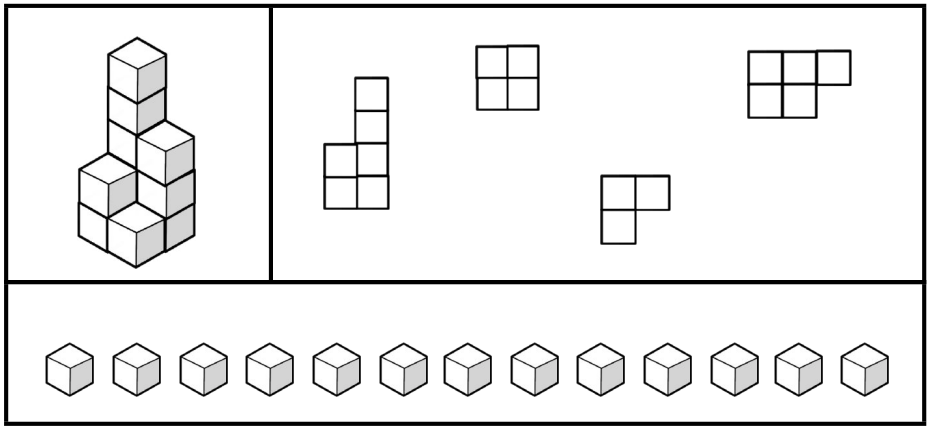

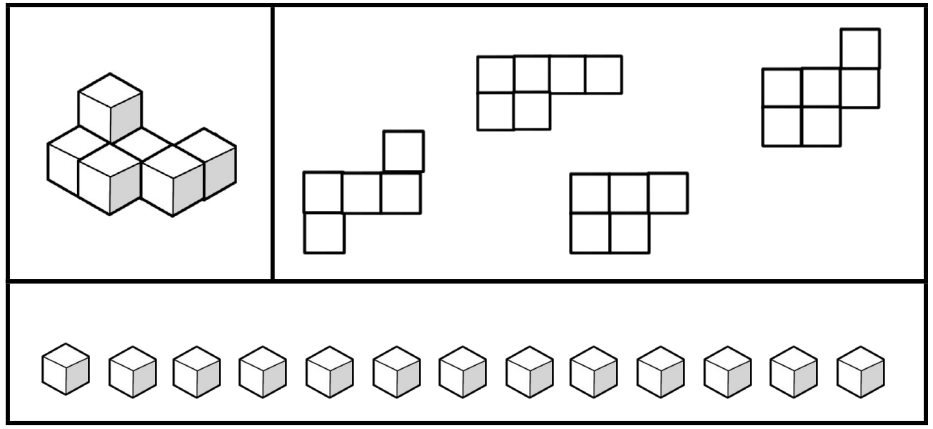

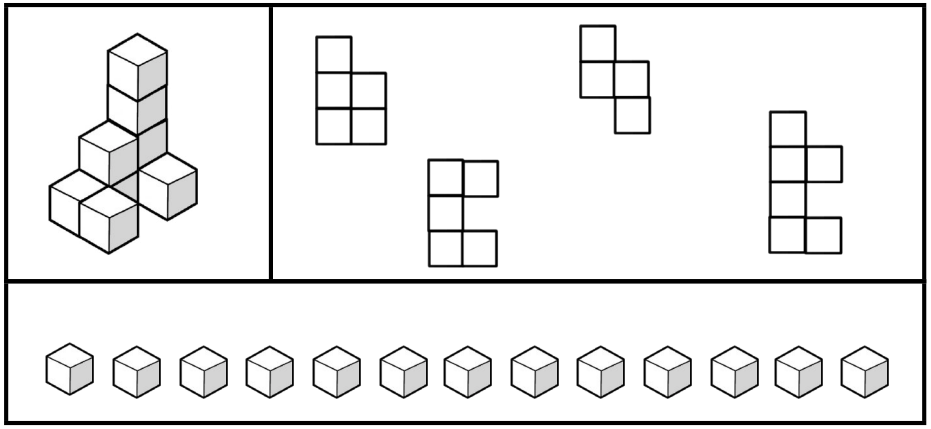

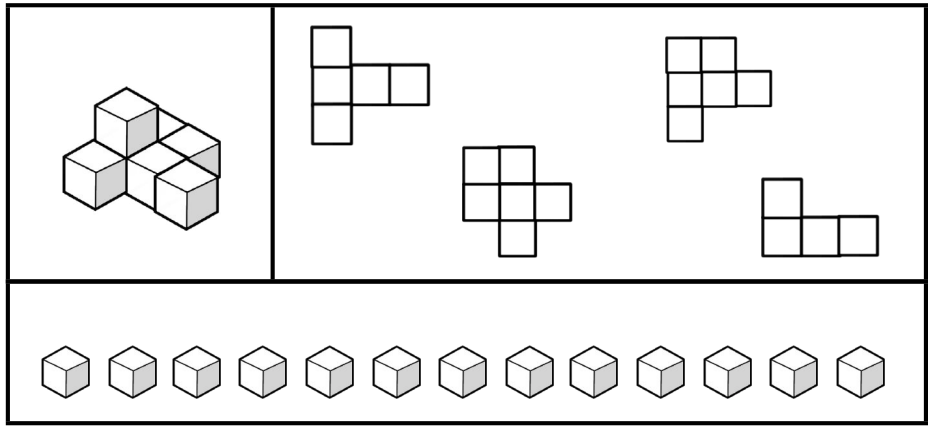

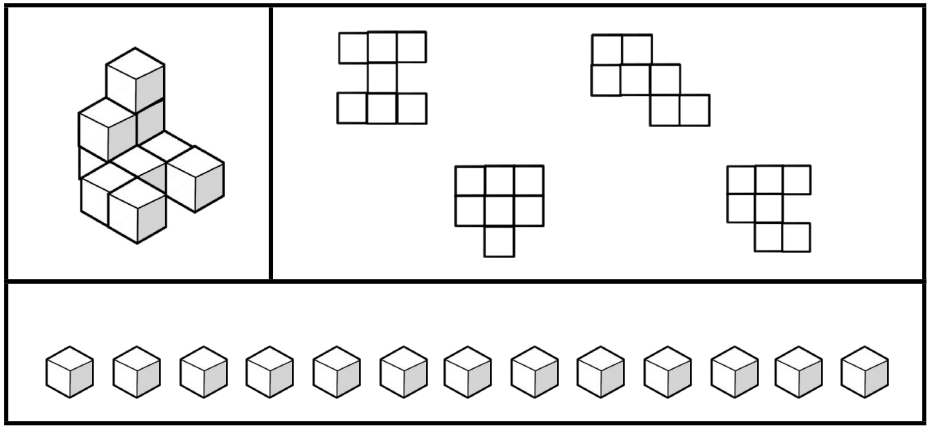

それぞれ鏡の前に置いてあるものはどのように映っていますか。赤色で○を付けましょう

レインボー先生

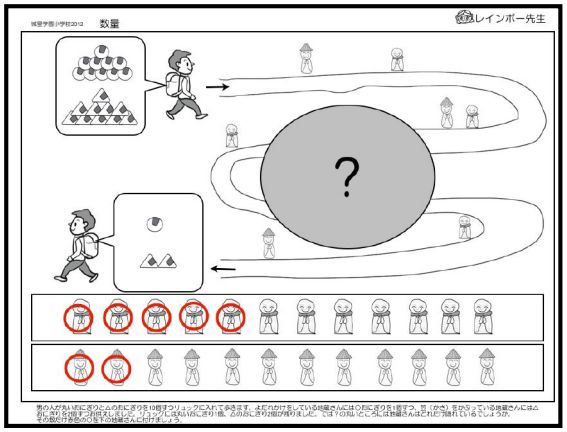

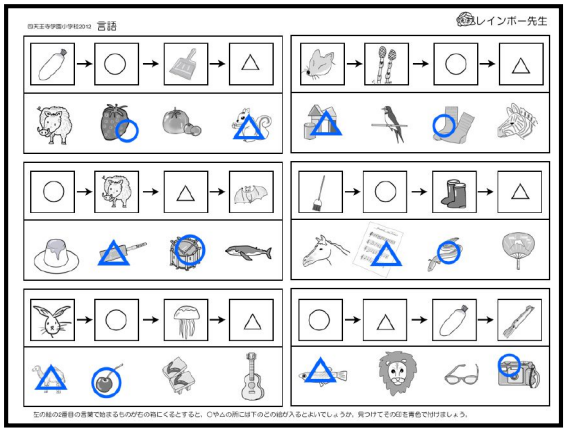

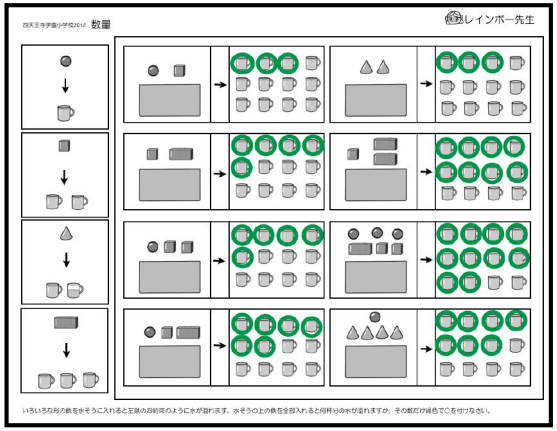

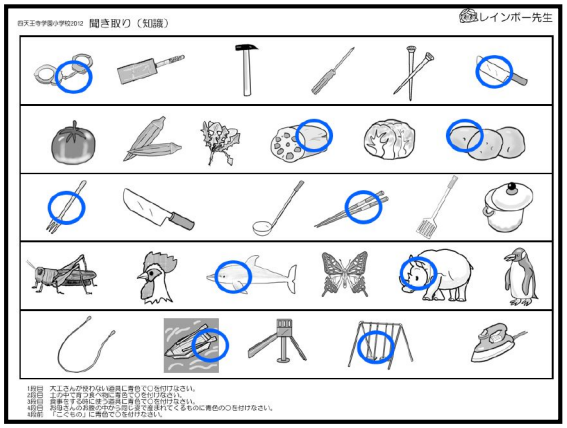

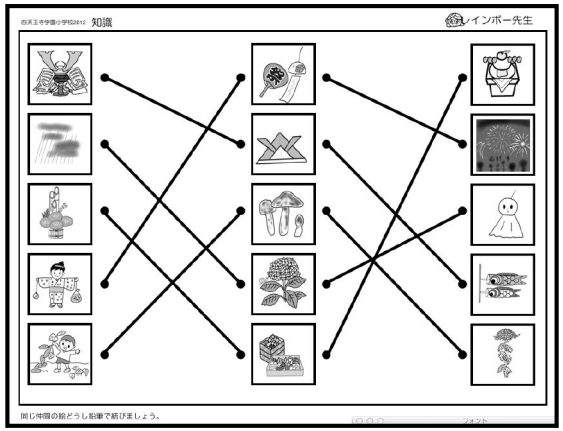

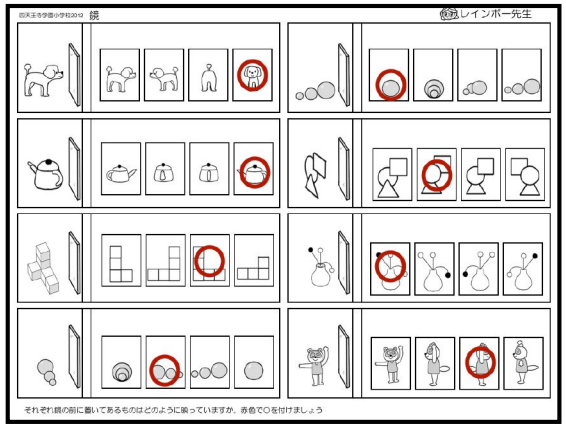

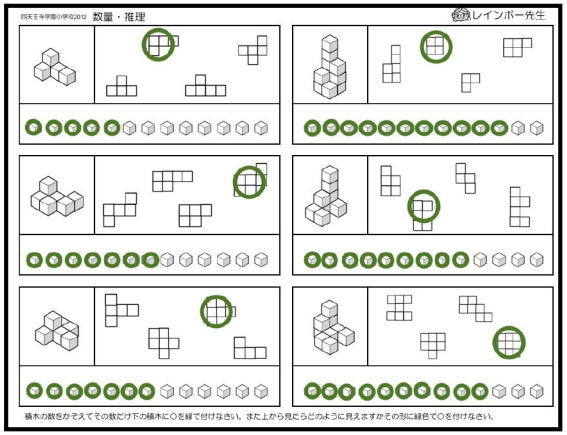

積木の数をかぞえてその数だけ下の積木に○を緑で付けなさい。また上から見たらどのように見えますかその形に緑色で○を付けなさい。

過去問2012解答（四天王寺学園小学校）

レインボー先生