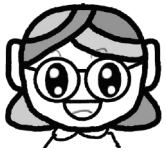

レインボー先生

関西学院初等部
2016過去問

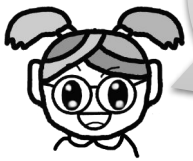

過去問に挑戦
絞った学習方法は的が小さくなり
当たりません。
いろんな学校の問題に挑戦すると
学力がアップ！

この過去問は学力アップの為、問題量や内容を少しかえている類似問題です。

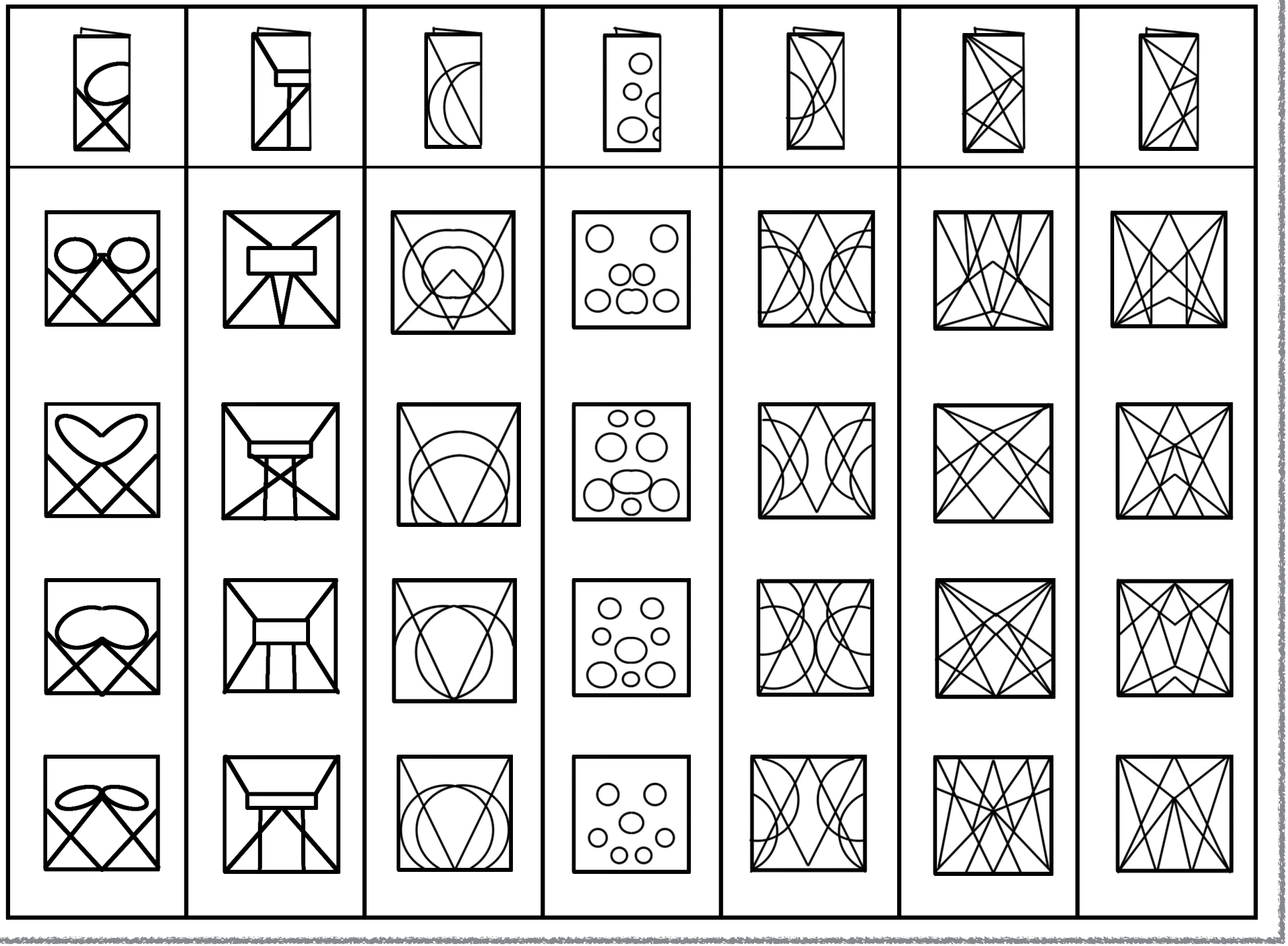

2　上の半分に折った紙をひろげると下のどれになるでしょうか。〇をつけましょう

レインボー先生

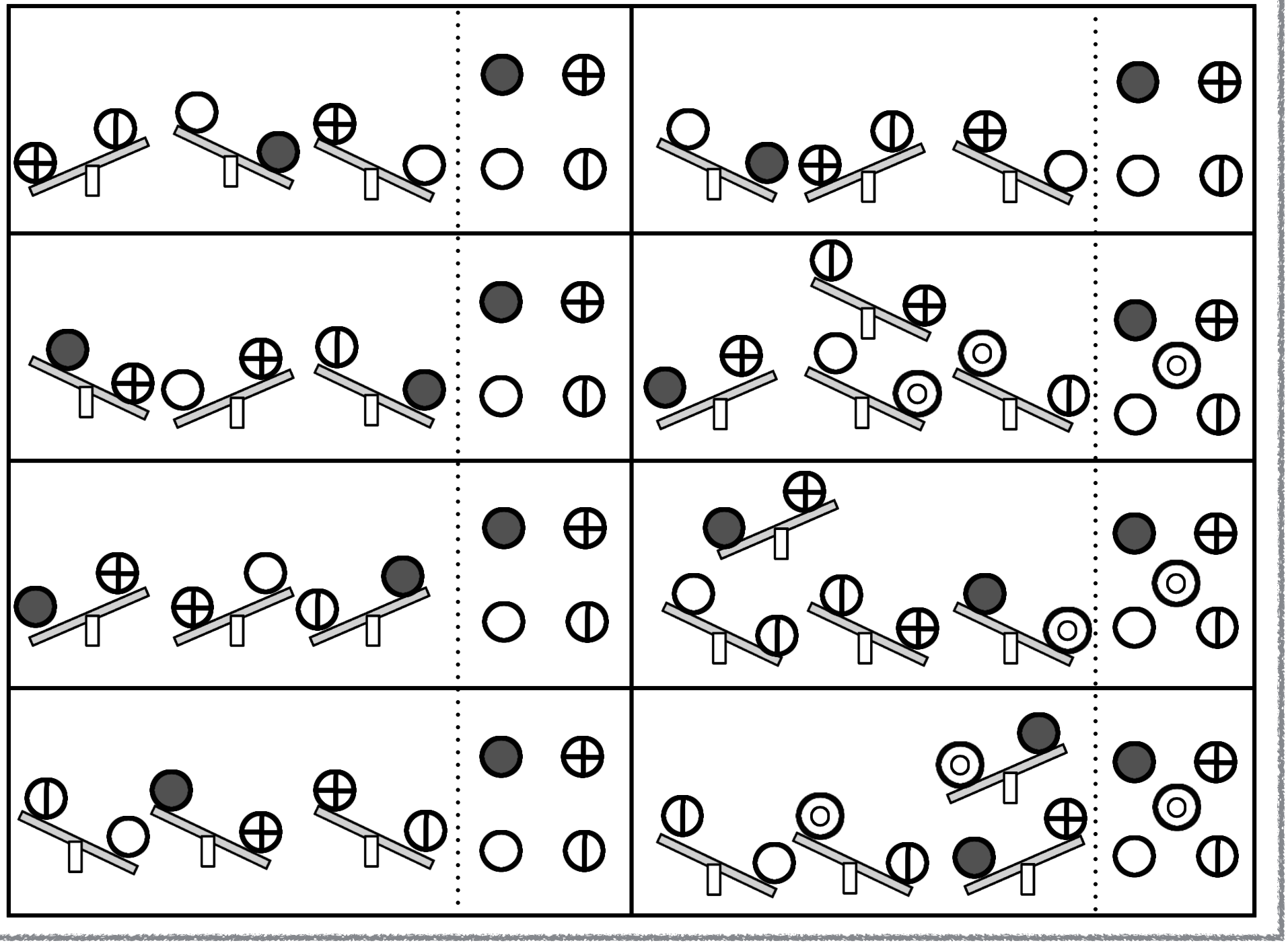

3 左のシーソーを見ながら、２番目に軽いものを右の中から見つけて〇をつけましょう。

レインボー先生

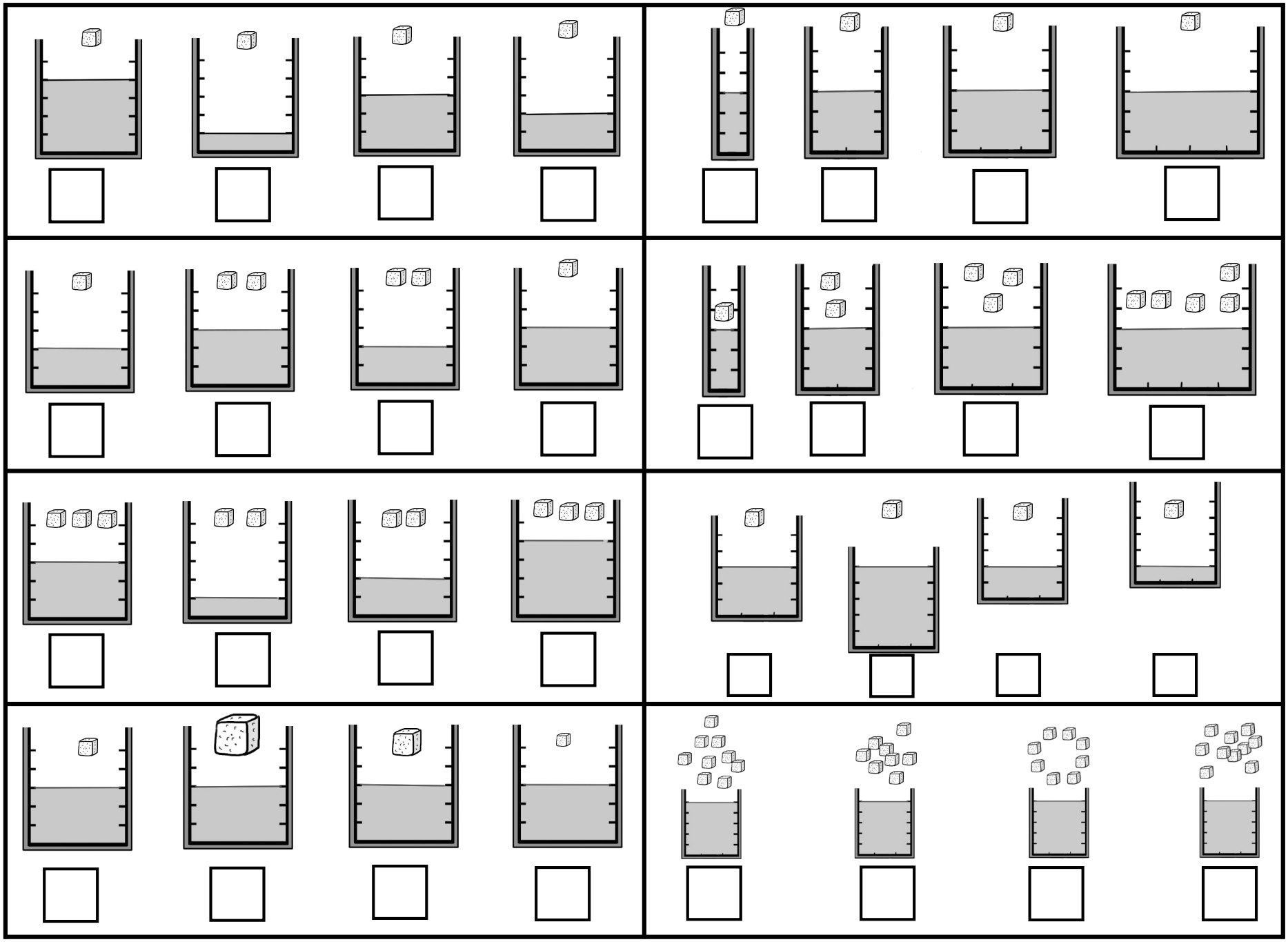

4 上の砂糖を水の中に入れたとき、一番甘くなるものを見つけて〇をつけましょう。

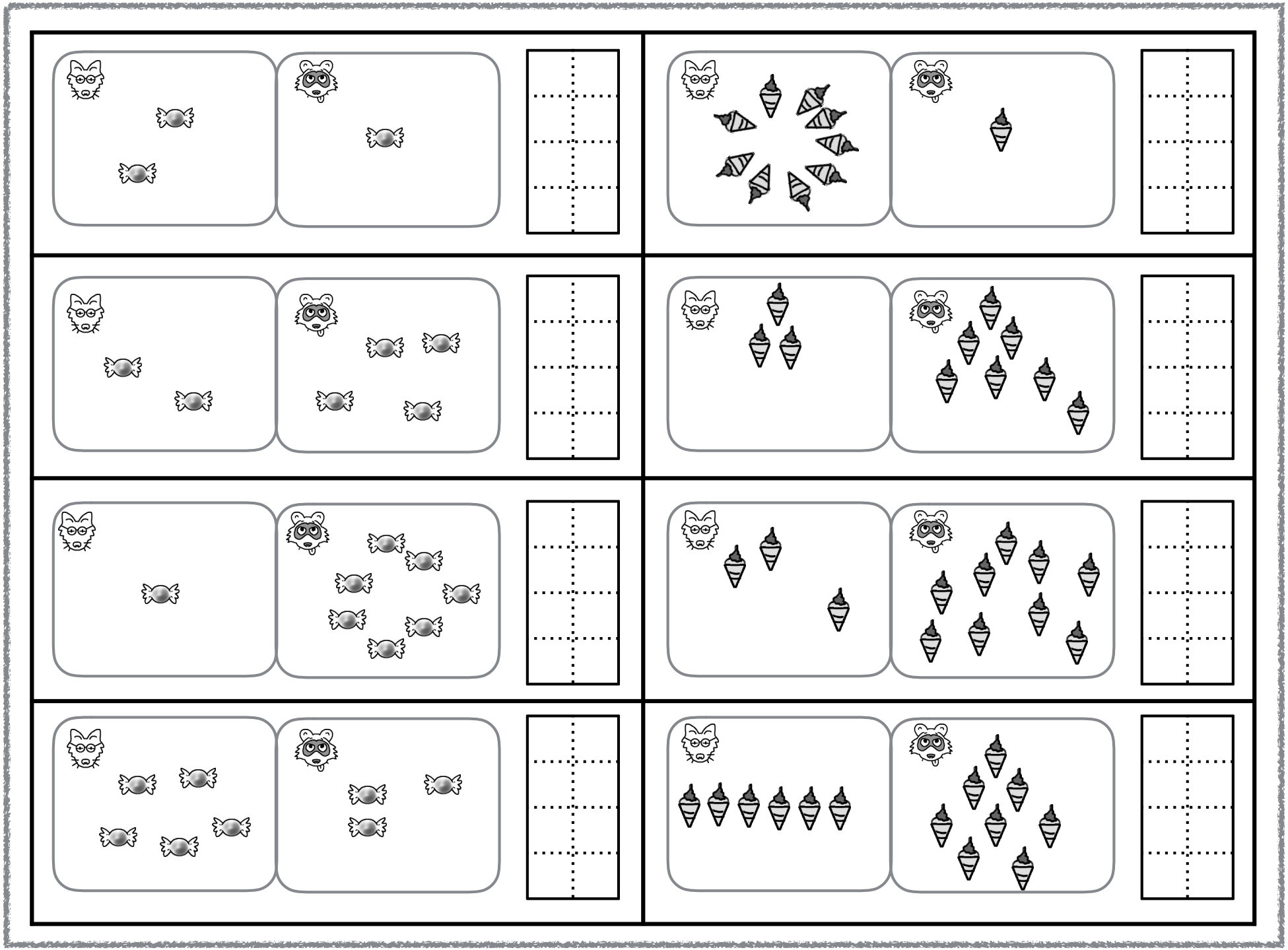

5 キツネとタヌキの食べ物の量を同じにするには、多いほうから少ないほうへ幾つあげるとよいですか。その数だけ右の箱に〇をかきましょう。

レインボー先生

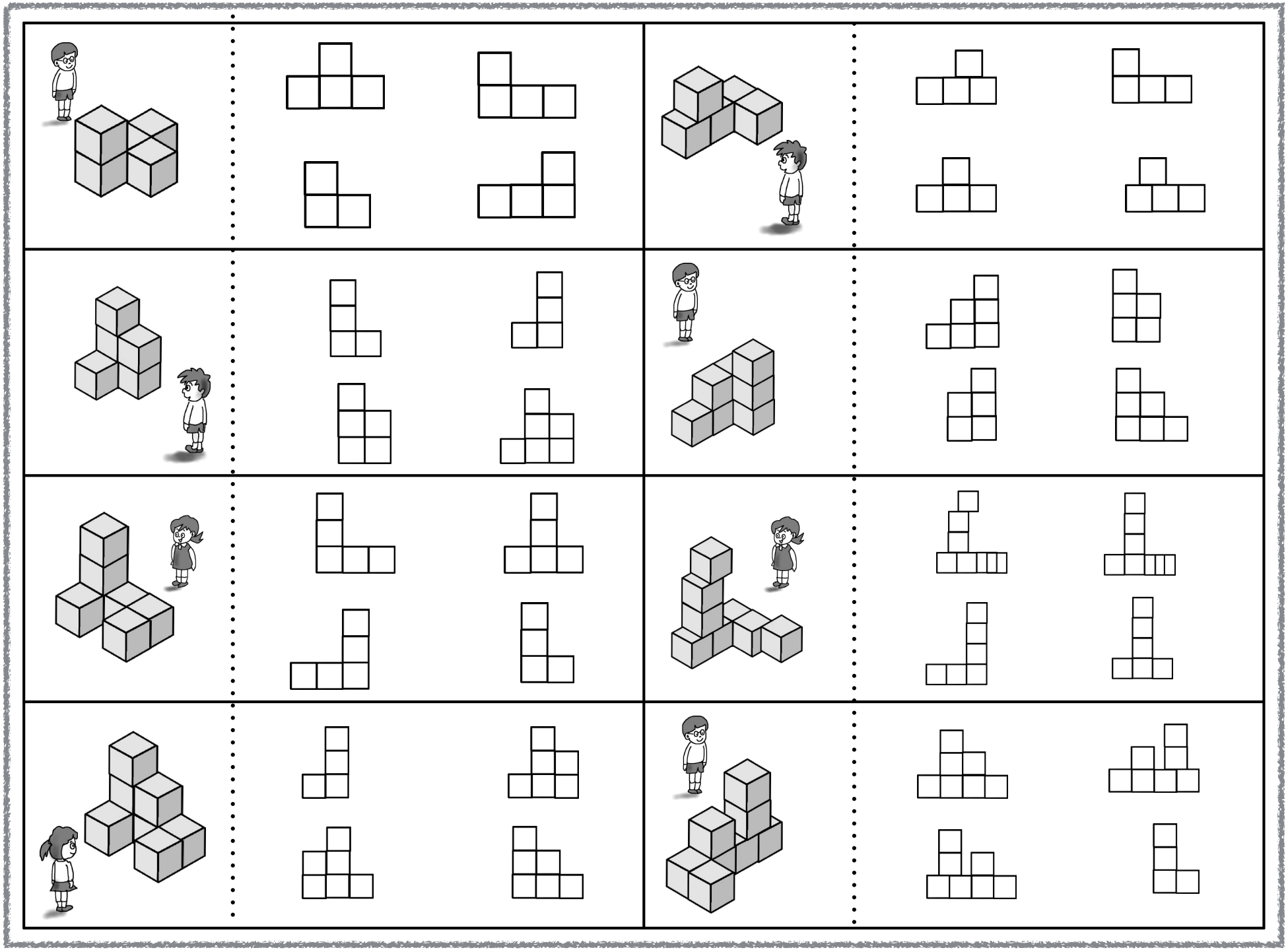

6 お友達から積木を見たときどのように見えますか。右から選んで〇をつけましょう。

レインボー先生

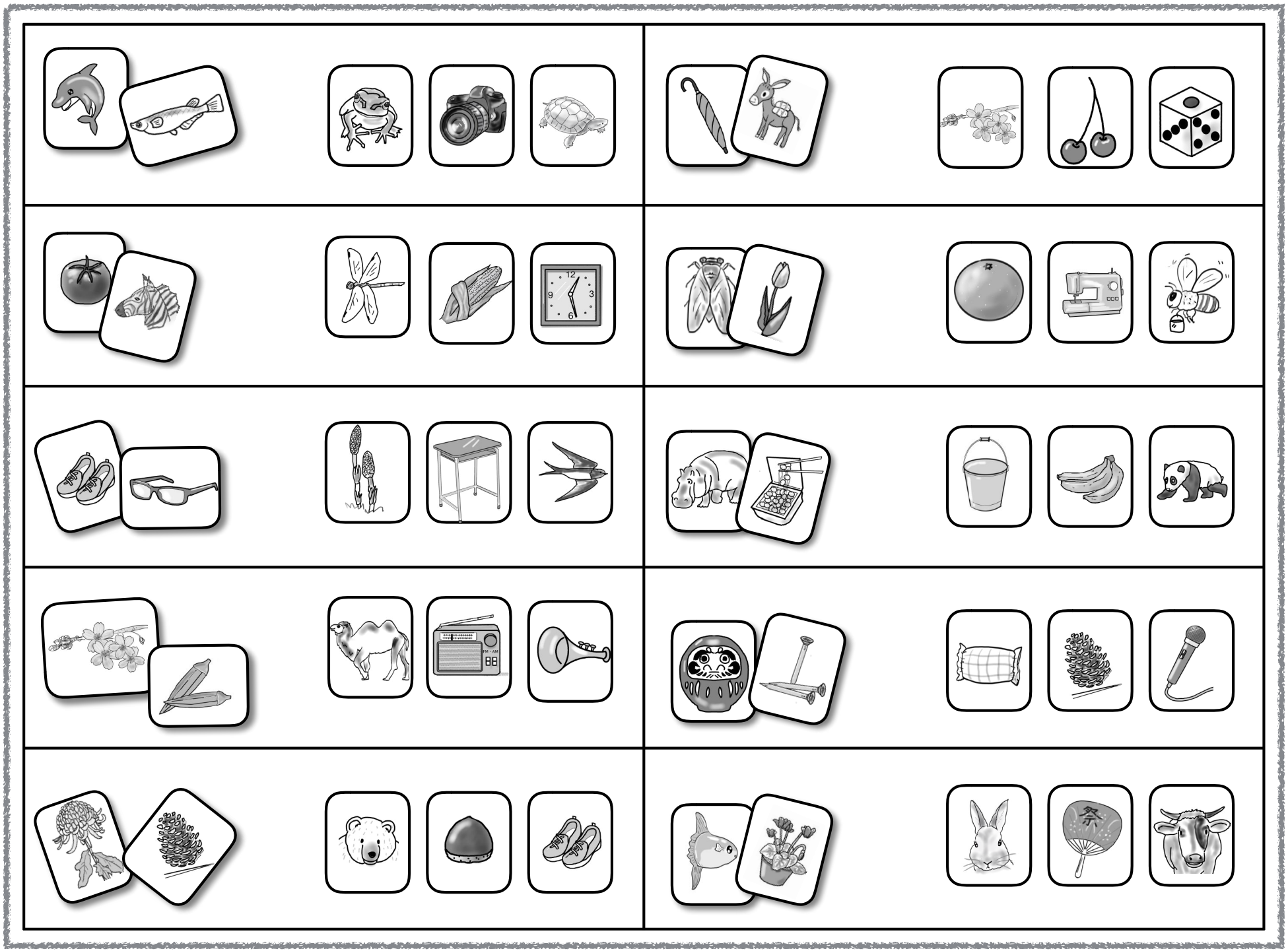

7 左の２枚のカードの間に右のカード１枚を挟むとしりとりができます。どのカードを選ぶとよいですか。○をつけましょう。

レインボー先生

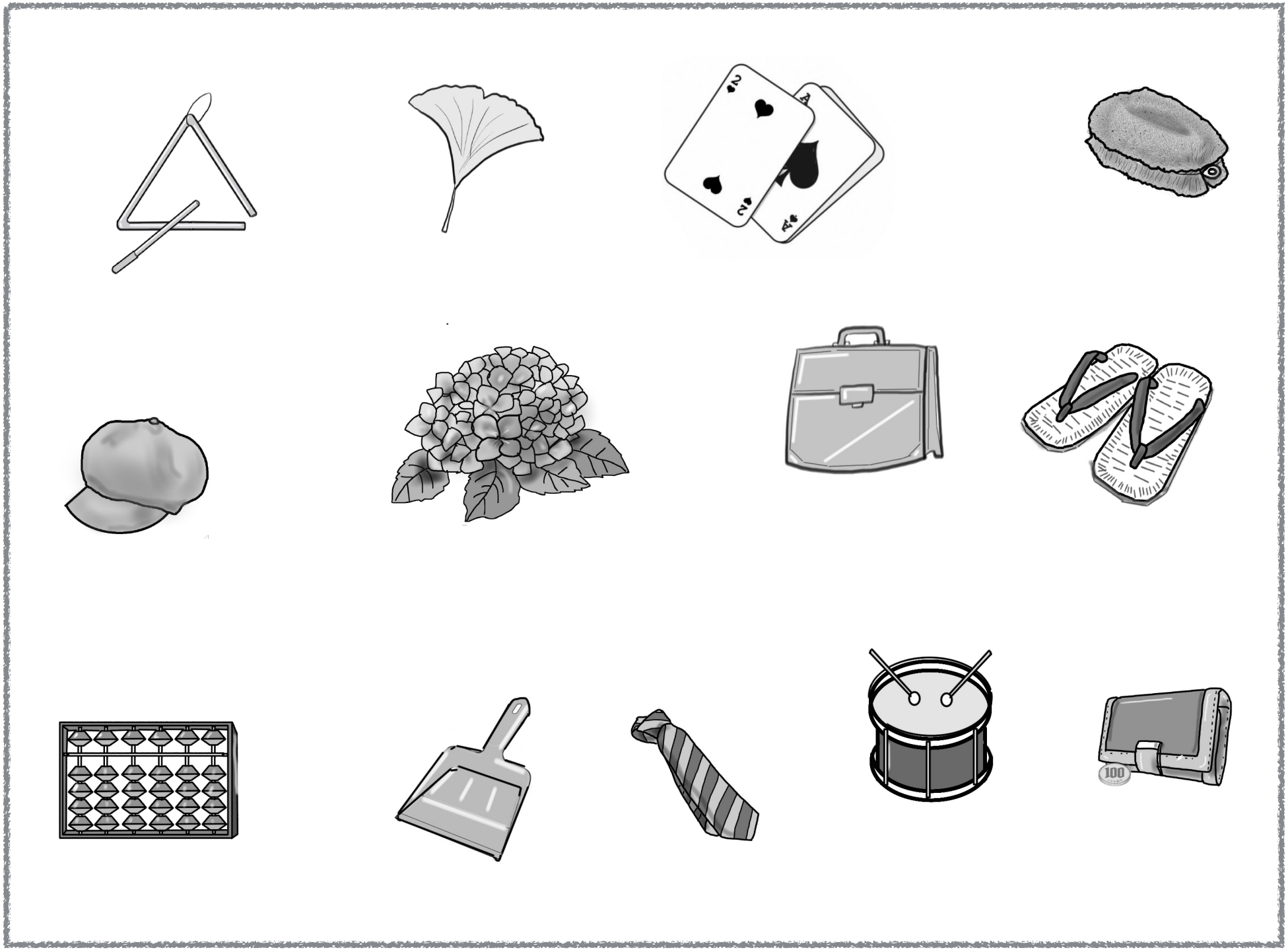

8 絵の名前の中に生き物と関係がある名前が入っているものを見つけてその絵に○をつけましょう。

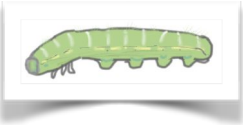
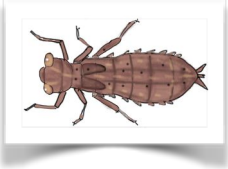
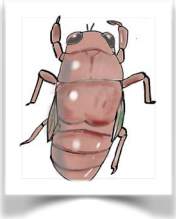
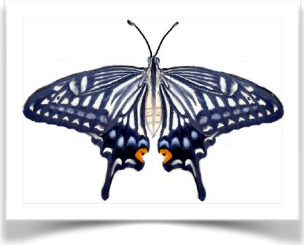
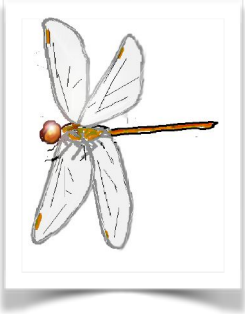
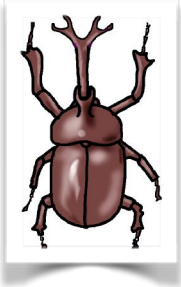
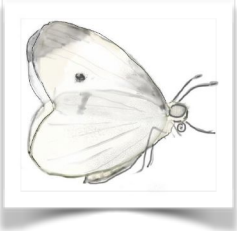
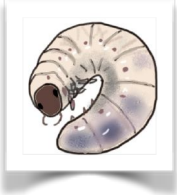
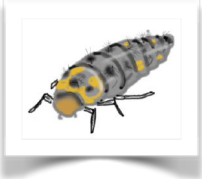
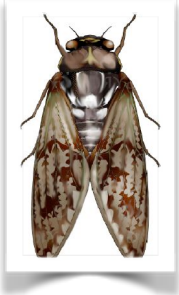
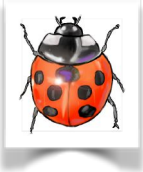
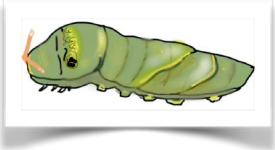

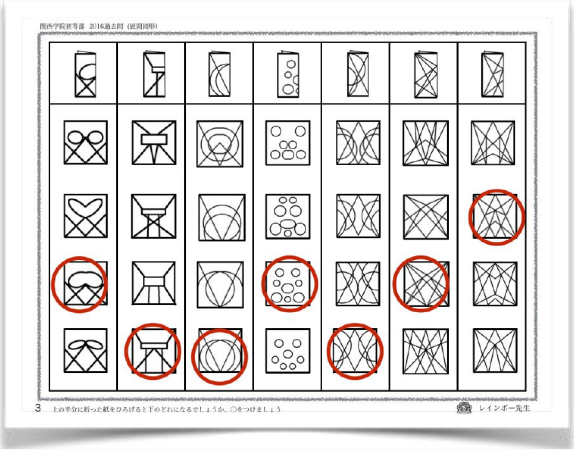

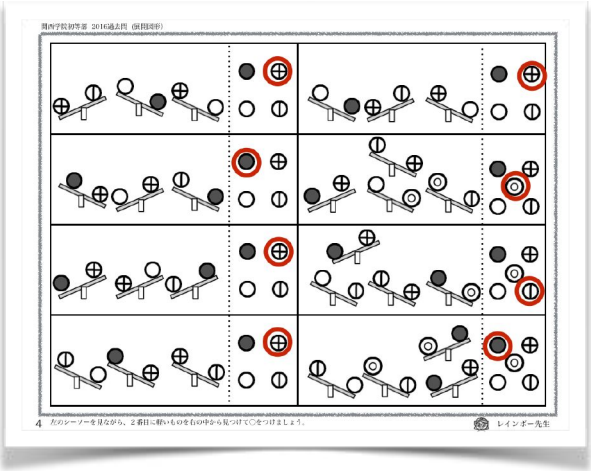

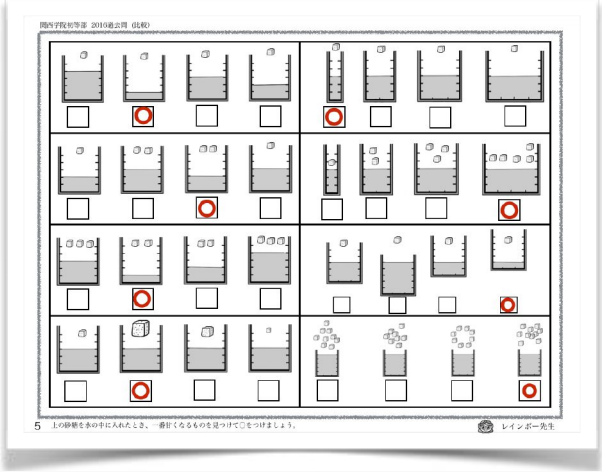

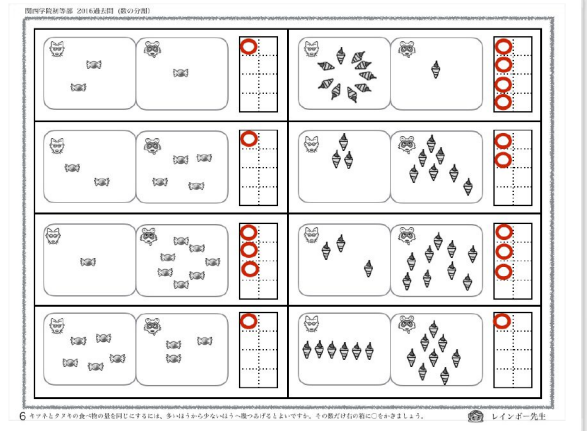

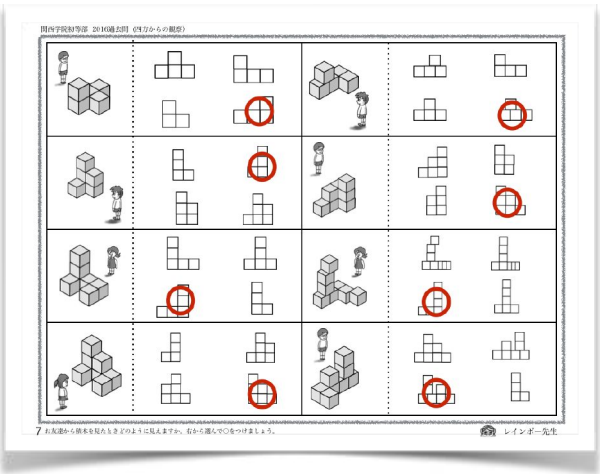

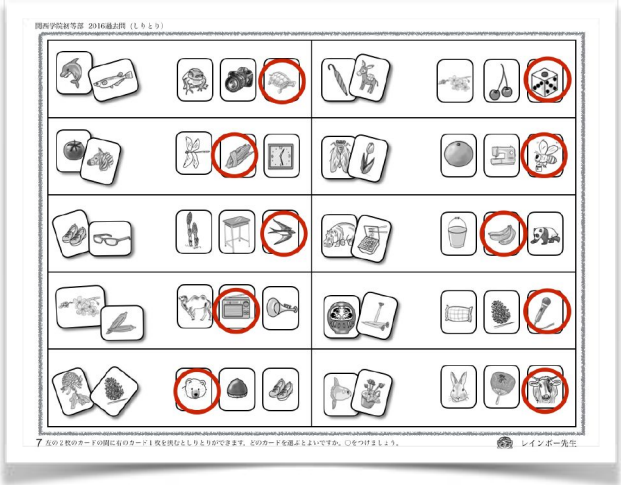

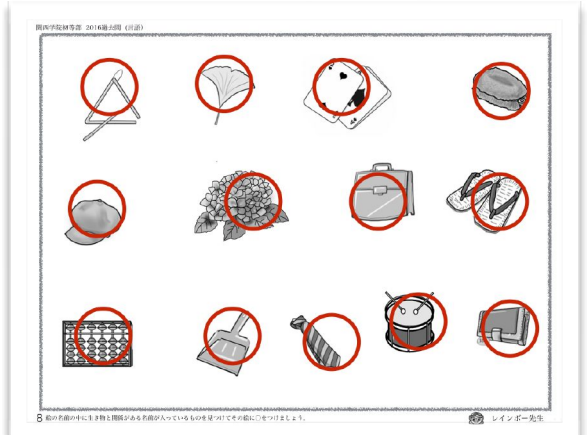

9 昆虫の親子どうし線で結びましょう。関係がない絵には当たらないようにしましょう。

レインボー先生

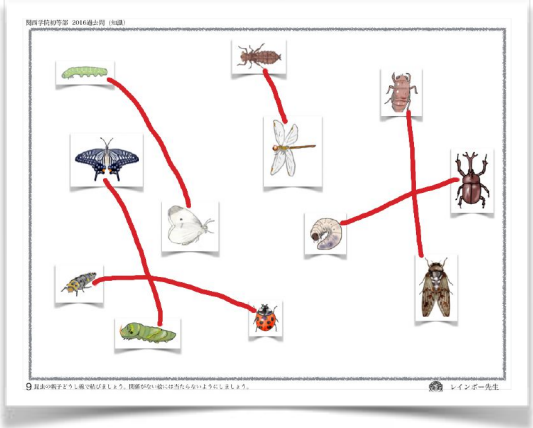

トライアングル　イ**チョウ**　**トラ**ンプ　た**わし**

ぼ**うし**　**アジ　サイ**　**カバ**ン　**ぞう**り

そ**ろば**ん　ちり**とり**　ネク**タイ**　**たい**こ　**さい**ふ